Name_____ Date_____

Major, Minor and Perfect Intervals IV

Write the note above the given note which completes the interval.

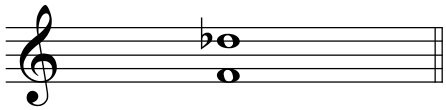

Example

m6

1

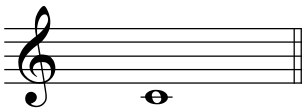

P5

2

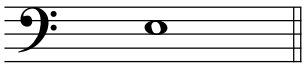

m3

3

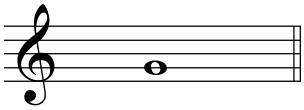

M6

4

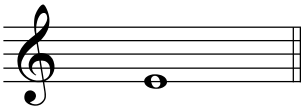

m7

5

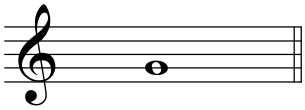

M3

6

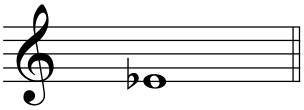

M6

7

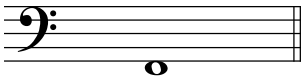

P4

8

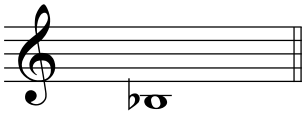

M7

9

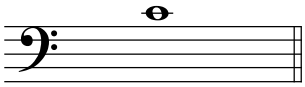

m3

10

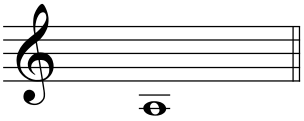

P8

11

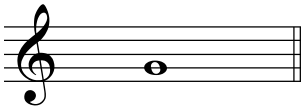

m6

12

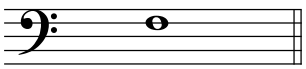

P5

13

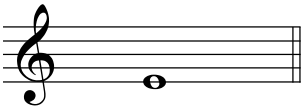

M2

14

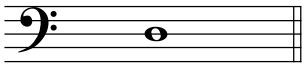

P4

15

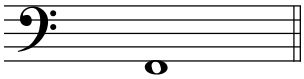

M6

16

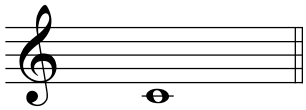

m2

17

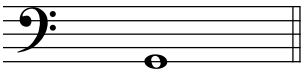

M7

18

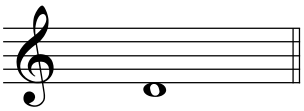

m6

19

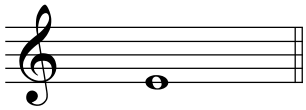

P4

20

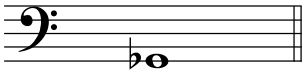

M3

21

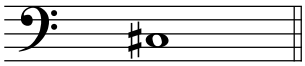

M6

22

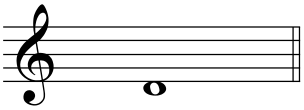

P8

23

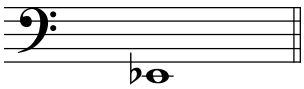

m7

24

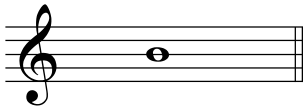

M3

Finale® Worksheets, Copyright © 2009 by MakeMusic, Inc.
MakeMusic grants permission to duplicate this worksheet for non-profit, educational use only, provided each copy includes this copyright notice.
Copies may not be sold or included in any materials offered for sale to the general public.